Contagem de Outono

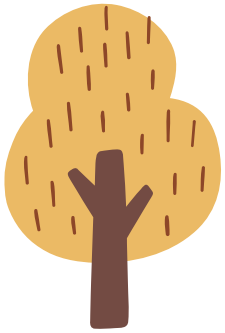

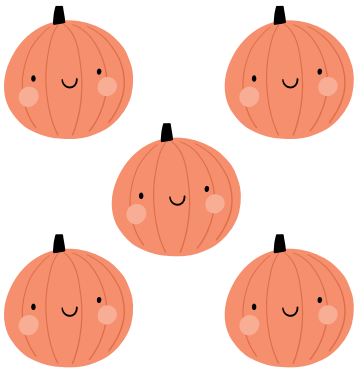

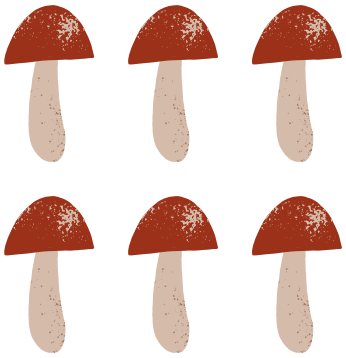

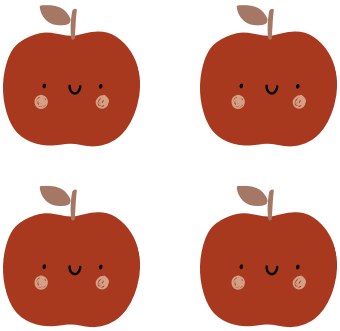

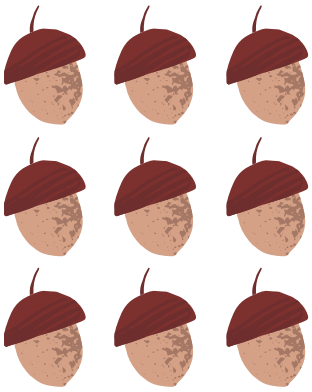

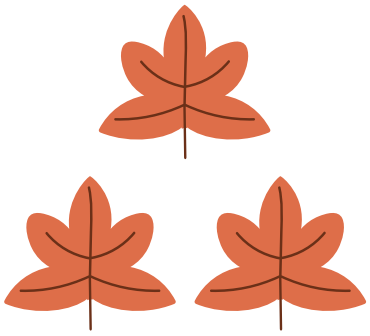

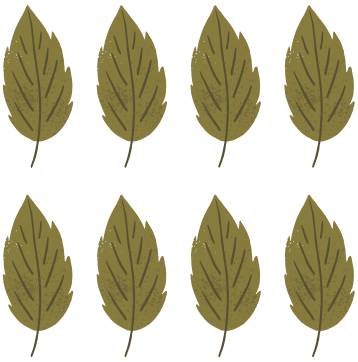

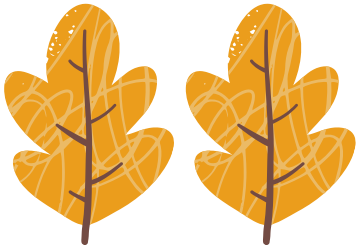

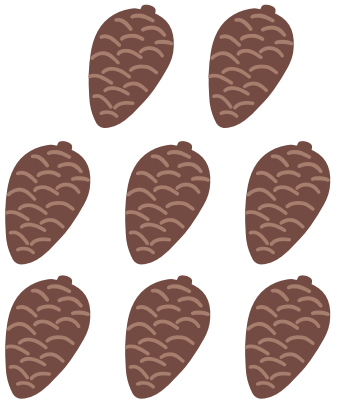

Conte e escreva o número de elementos de outono que você vê.

Contagem de Outono

RESPOSTAS

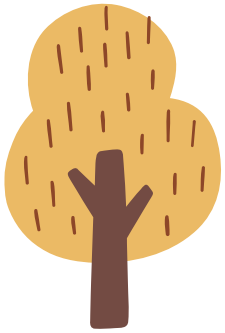	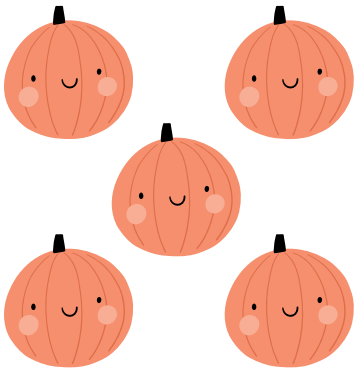	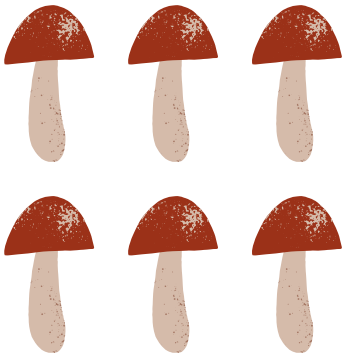
1 um	5 cinco	6 seis
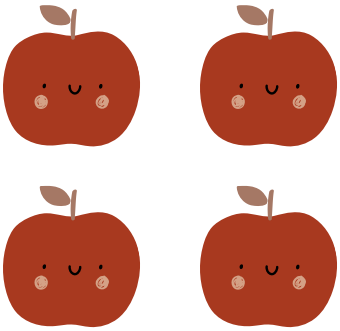	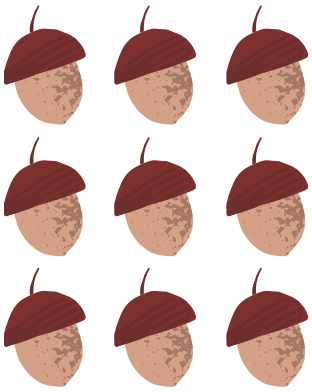	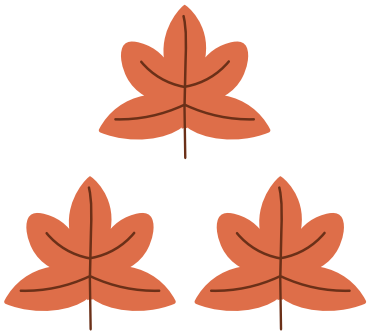
4 quatro	9 nove	3 tres
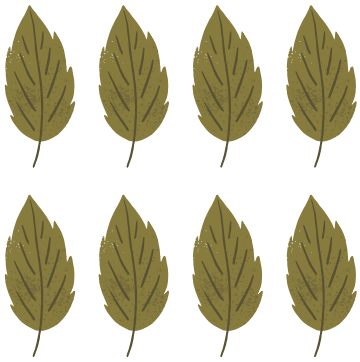	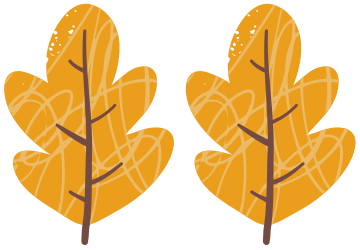	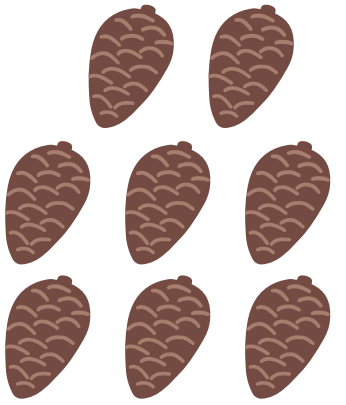
8 oito	2 dois	7 sete